Contributor

FOR TEACHERS for students

www.forteachersforstudents.com.au

Copyright © FOR TEACHERS for students

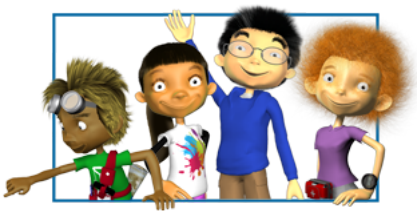

ALL ABOUT AUSTRALIAN COINS

Look, cover, draw, check

Name: _____

Look at each coin, cover it up and try and draw it from memory. There is space for the obverse and reverse (heads and tails) side of each coin.

Five cent coin – obverse (heads)	Twenty cent coin – obverse (heads)	Ten cent coin – obverse (heads)
Five cent coin - reverse (tails)	Twenty cent coin - reverse (tails)	Ten cent coin - reverse (tails)

☑ Lower Primary ☐ Primary ☐ Middle Years

Copyright © FOR TEACHERS for students

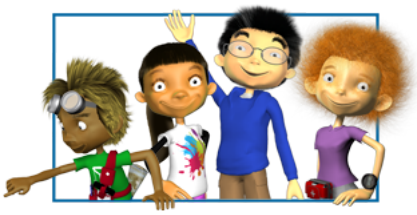

ALL ABOUT AUSTRALIAN COINS

Fifty cent coin – obverse (heads)	Two dollar coin – obverse (heads)	One dollar coin – obverse (heads)
Fifty cent coin - reverse (tails)	Two dollar coin – reverse (tails)	One dollar coin - reverse (tails)