Contributor

FOR TEACHERS for students

www.forteachersforstudents.com.au

Copyright © FOR TEACHERS for students

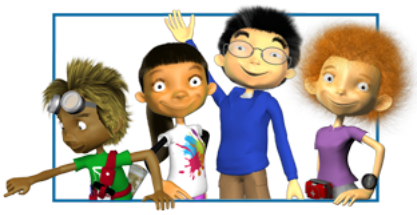

ALL ABOUT AUSTRALIAN COINS

Make the total

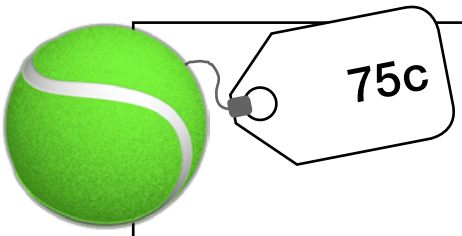

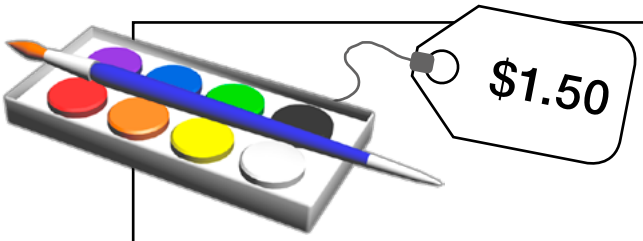

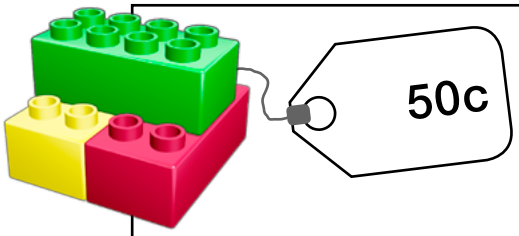

Name: _____

In the space next to each item, draw coins that make its total.

☑ Lower Primary ☐ Primary ☐ Middle Years

Contributor

FOR TEACHERS for students

www.forteachersforstudents.com.au

Copyright © FOR TEACHERS for students

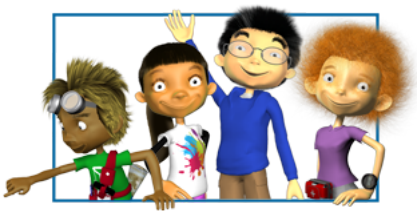

ALL ABOUT AUSTRALIAN COINS

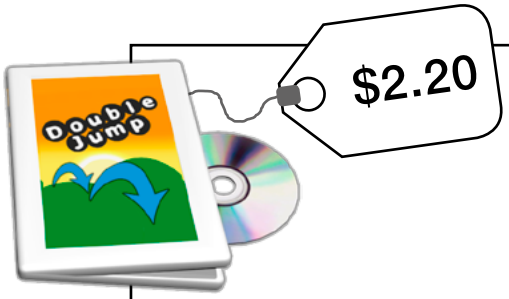

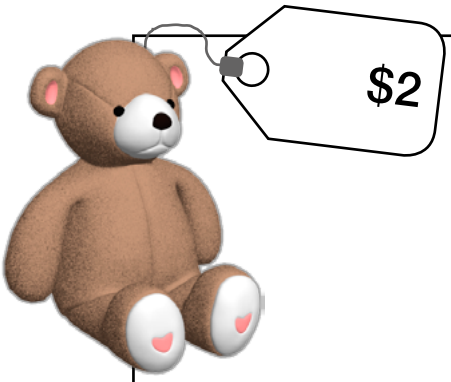

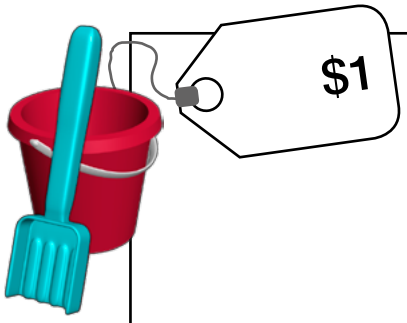

Next to each item, draw two different ways to make its total using coins.

☑ Lower Primary ☐ Primary ☐ Middle Years